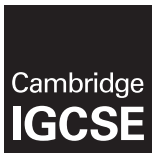

Cambridge International Examinations
Cambridge International General Certificate of Secondary Education

CO-ORDINATED SCIENCES **0654/11**

Paper 1 Multiple Choice (Core) **May/June 2018**

45 minutes

Additional Materials: Multiple Choice Answer Sheet
Soft clean eraser
Soft pencil (type B or HB is recommended)

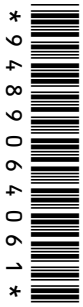

READ THESE INSTRUCTIONS FIRST

Write in soft pencil.
Do not use staples, paper clips, glue or correction fluid.
Write your name, Centre number and candidate number on the Answer Sheet in the spaces provided unless this has been done for you.
DO **NOT** WRITE IN ANY BARCODES.

There are **forty** questions on this paper. Answer **all** questions. For each question there are four possible answers **A**, **B**, **C** and **D**.
Choose the **one** you consider correct and record your choice in **soft pencil** on the separate Answer Sheet.

Read the instructions on the Answer Sheet very carefully.

Each correct answer will score one mark. A mark will not be deducted for a wrong answer.
Any rough working should be done in this booklet.
A copy of the Periodic Table is printed on page 16.
Electronic calculators may be used.

This document consists of **16** printed pages.

IB18 06_0654_11/3RP
© UCLES 2018

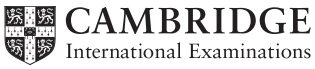

1 Which rows correctly match characteristics of living things with their descriptions?

	characteristic	description
1	excretion	removing the waste products of metabolism
2	growth	making more living things of the same type
3	nutrition	taking in or producing food
4	respiration	releasing energy from food

A 1, 2 and 4 **B** 1, 3 and 4 **C** 1 and 3 only **D** 2 and 4 only

2 Which statement about cells is correct?

A Cell membranes are found only in animal cells.

B Cell membranes are found only in plant cells.

C Cell walls are found only in animal cells.

D Cell walls are found only in plant cells.

3 Tests were carried out on a colourless liquid, with the following results.

test	colour obtained
Benedict's	blue
biuret	purple
iodine	blue/black

What did the colourless liquid contain?

A protein only

B protein and reducing sugar only

C protein and starch only

D protein, reducing sugar and starch

© UCLES 2018

4

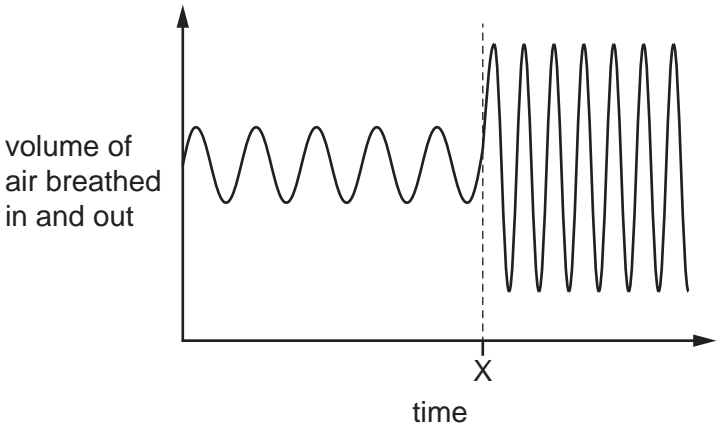

The graph shows the volume of air breathed in and out over a period of time.

What happens after time X?

	breathing rate	breathing volume
A	decreases	decreases
B	decreases	increases
C	increases	decreases
D	increases	increases

5 The word equation for aerobic respiration is shown.

oxygen + ... → carbon dioxide + water

Which molecule is missing from the equation?

A glucose

B glycogen

C starch

D sucrose

6 By which process does oxygen pass from the alveoli to the blood capillaries in the lungs?

A diffusion

B evaporation

C secretion

D transpiration

7

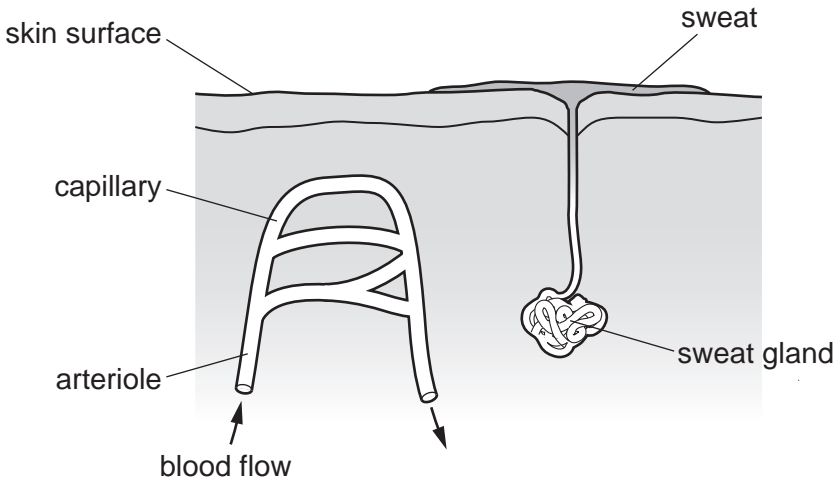

The diagram shows a section through the skin of a person who is sweating.

What happens to the arteriole and what will be the effect on heat loss when a person is sweating?

	arteriole	heat loss
A	vasoconstricts	decreases
B	vasoconstricts	increases
C	vasodilates	decreases
D	vasodilates	increases

8 Which statement about reproduction is correct?

A Diploid gametes are produced in sexual reproduction.

B Diploid zygotes are produced in sexual reproduction.

C Genetically identical offspring are produced in sexual reproduction.

D Haploid zygotes are produced in sexual reproduction.

9 Which statement about flowers is correct?

A The anther and stigma are parts of the carpel.

B The anther and stigma are parts of the stamen.

C The ovary and stigma are parts of the carpel.

D The ovary and stigma are parts of the stamen.

10

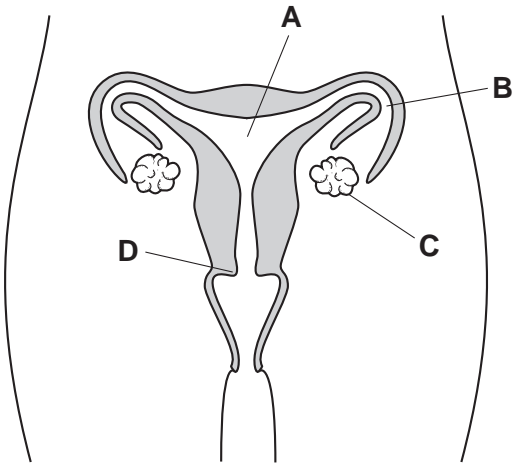

The diagram shows the female reproductive system.

In which labelled part is the egg usually fertilised?

11 Which statement describes why humans use artificial selection in the breeding of animals?

A The animals are better suited to their environment.

B The animals are genetically identical to each other.

C The animals contain genes from another species.

D The animals have increased economic importance.

12

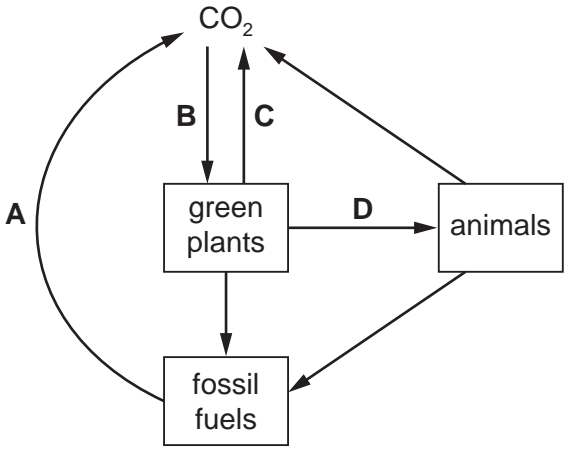

The diagram shows a simplified carbon cycle.

Which labelled arrow represents respiration?

13 What are the likely consequences of the large scale clearing of forests?

	flooding	number of species
A	decrease	decrease
B	decrease	increase
C	increase	decrease
D	increase	increase

14 Which statement about liquids is correct?

A They have a fixed shape and a fixed volume.

B They have a fixed shape but not a fixed volume.

C They have no fixed shape but they do have a fixed volume.

D They have no fixed shape and no fixed volume.

15 Pure copper chloride can be obtained from a mixture of powdered copper and solid copper chloride.

Three stages in the method are listed.

P add water and stir

Q crystallise

R filter

In which order are these stages carried out in order to obtain pure copper chloride from the mixture?

A P → Q → R

B P → R → Q

C R → P → Q

D R → Q → P

16 An ion of sodium has the symbol $^{23}_{11}Na^{+}$.

Which row shows the number of protons and the number of electrons in this ion?

	number of protons	number of electrons
A	11	10
B	11	12
C	12	11
D	12	13

17 A rock contains three ores, galena (PbS), copper pyrites ($CuFeS_2$) and cinnabar (HgS).

How many metals are present in this rock?

A 3 **B** 4 **C** 5 **D** 8

18

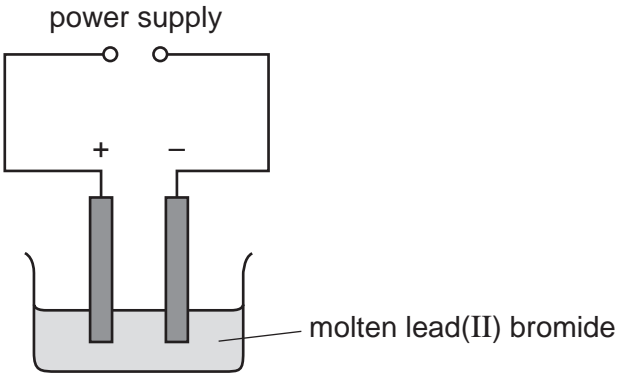

Molten lead(II) bromide is electrolysed as shown.

An element is produced at the negative electrode.

What is the name of the element and of the negative electrode?

	element	negative electrode
A	bromine	anode
B	bromine	cathode
C	lead	anode
D	lead	cathode

19 Dilute hydrochloric acid is added to lumps of calcium carbonate.

Which change decreases the rate of the reaction?

A Decrease the temperature of the acid.

B Increase the concentration of the acid.

C Use a larger volume of the acid.

D Use powdered calcium carbonate.

20

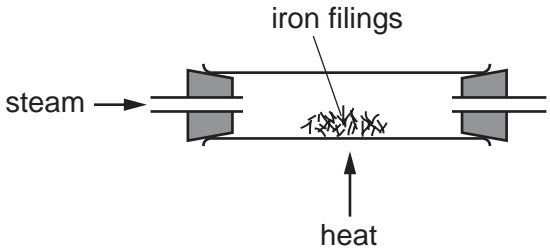

When iron is heated with steam, a black solid is formed.

The equation for the reaction is shown.

iron + water → iron oxide + hydrogen

Which statement about this reaction is correct?

A Iron has been oxidised because it has gained oxygen.

B Iron has been reduced because it removed oxygen from water.

C Iron oxide has been reduced because it contains oxygen.

D Water has been oxidised because it contains oxygen.

21 When aqueous sodium hydroxide is added to a solution of salt P, a white precipitate is produced.

The white precipitate dissolves in excess aqueous sodium hydroxide.

When a solution containing aqueous barium ions is added to a solution of salt P under acidic conditions, a white precipitate is produced.

What is P?

A iron(II) chloride

B iron(II) sulfate

C zinc chloride

D zinc sulfate

22 Which statement about the elements in the Periodic Table is correct?

A Group I elements become less reactive down the group.

B Group VII elements become less reactive down the group.

C The elements are arranged in mass number order.

D The elements become more metallic from left to right.

23 Which property explains why aluminium is used to make food containers?

A It has a low density.

B It has a high strength.

C It is resistant to corrosion.

D It is very shiny.

24

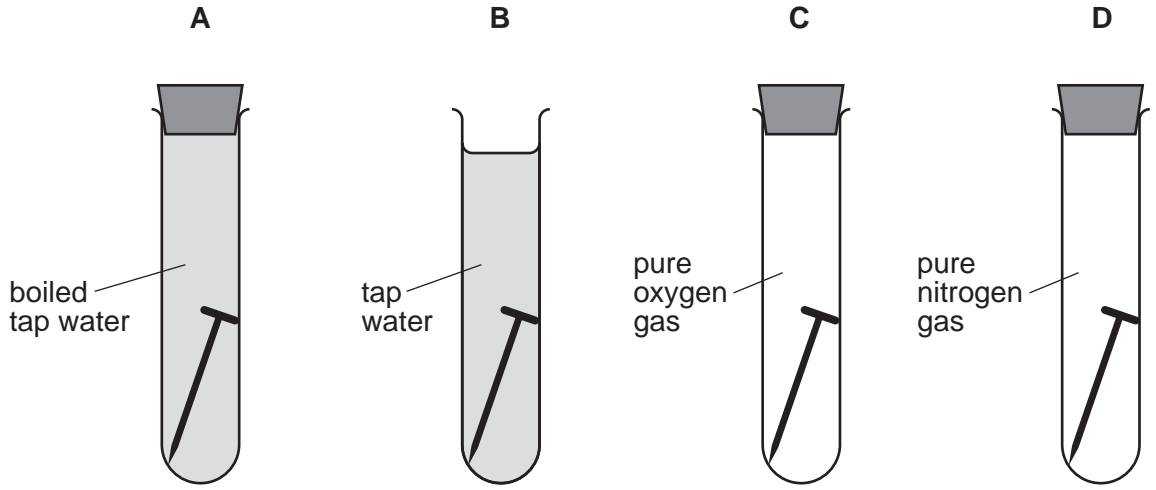

Four iron nails are placed in four test-tubes as shown.

In which test-tube does the iron nail rust most quickly?

25 Other than hydrogen and oxygen, which substance provides only **one** of the essential elements for plant growth?

A K_3PO_4 **B** KNO_3 **C** $(NH_4)_3PO_4$ **D** NH_4NO_3

26 Calcium carbonate is decomposed by heating in an industrial process.

The equation for this reaction is shown.

calcium carbonate → calcium oxide + carbon dioxide

Which statement is **not** correct?

A The common name for calcium carbonate is limestone.

B The common name for calcium oxide is lime.

C Calcium oxide is used to neutralise alkaline soil.

D Calcium oxide is used to neutralise industrial waste products.

27 What are the products of the complete combustion of ethanol?

A carbon dioxide, carbon monoxide and water

B carbon dioxide and water only

C carbon dioxide only

D carbon monoxide and water only

28

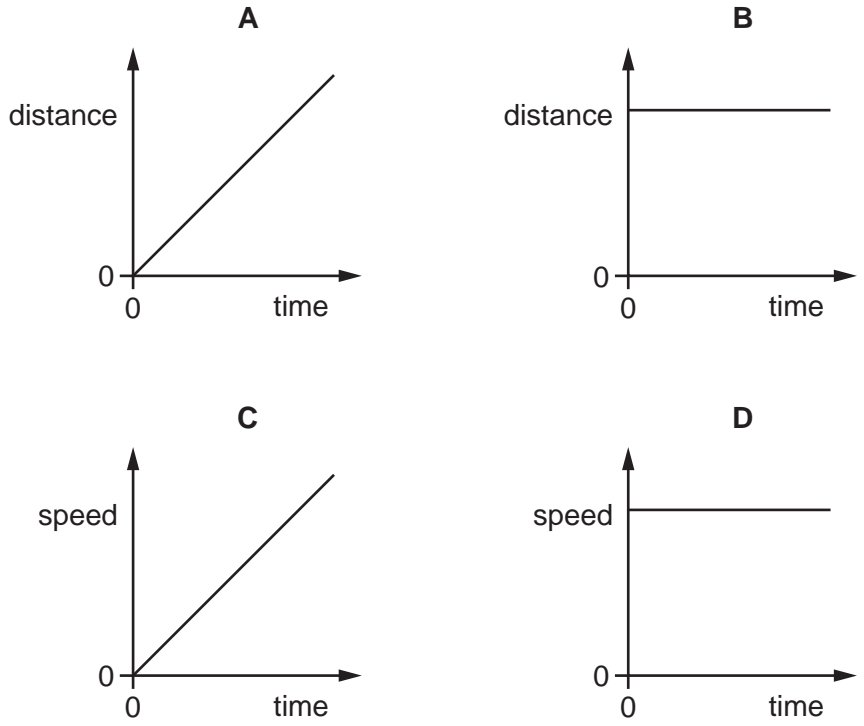

The diagrams show two distance-time graphs and two speed-time graphs.

Which graph represents the motion of an object that is accelerating?

29

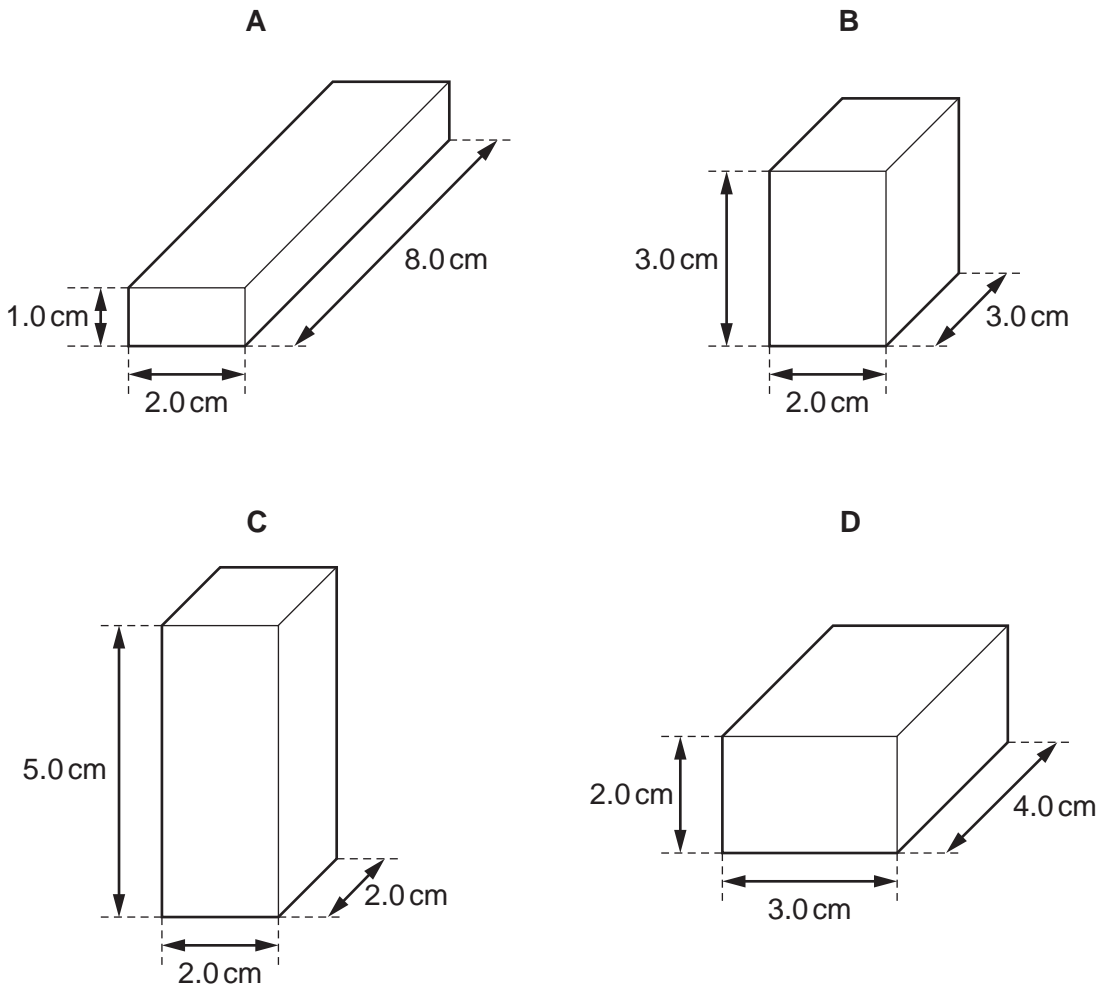

The diagrams show four solid blocks with the same mass.

Which block is made from the **least** dense material?

30

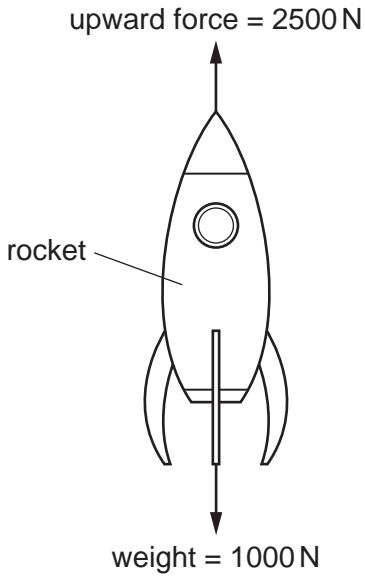

The diagram shows the two forces acting on a rocket as it travels upwards.

What is the size of the resultant force acting on the rocket?

A 0 N **B** 1500 N **C** 2500 N **D** 3500 N

31

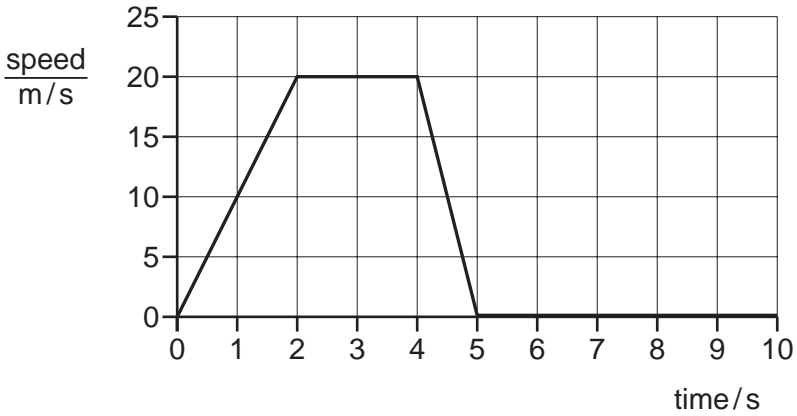

The speed-time graph represents the motion of a car.

Between which times does the car have the most kinetic energy?

A 0 s and 2.0 s

B 2.0 s and 4.0 s

C 4.0 s and 5.0 s

D 5.0 s and 10 s

32 A man does a known amount of work when he climbs up a ladder.

Which other quantity must be known in order to determine the power he produces?

A the acceleration of free fall

B the height of the ladder

C the time taken

D the weight of the man

33

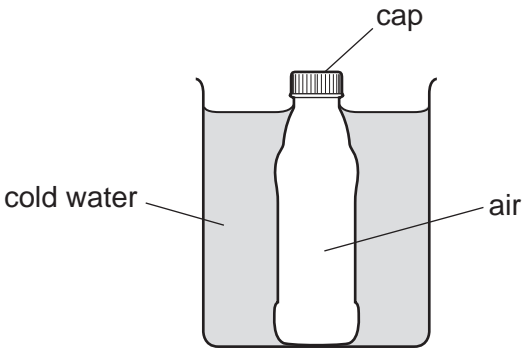

A glass bottle containing warm air is sealed with a screw cap and then cooled in cold water.

The contraction of the glass bottle can be ignored.

What remains the same during the cooling?

A the air pressure inside the bottle

B the energy of the air molecules in the bottle

C the force on the cap made by the air molecules in the bottle

D the volume of air in the bottle

34 Which change of state is condensation?

A gas to liquid

B liquid to gas

C liquid to solid

D solid to liquid

35 Light travelling in a glass block strikes the inside surface of the block at the critical angle.

What is the size of the angle of refraction?

A equal to the critical angle

B between the critical angle and 90°

C exactly 90°

D greater than 90°

36 Infra-red, microwaves, visible light and X-rays are all electromagnetic waves.

Which list puts these waves in order of wavelength with the greatest wavelength first?

A infra-red, visible, X-rays, microwaves

B microwaves, infra-red, visible, X-rays

C visible, X-rays, microwaves, infra-red

D X-rays, microwaves, infra-red, visible

37

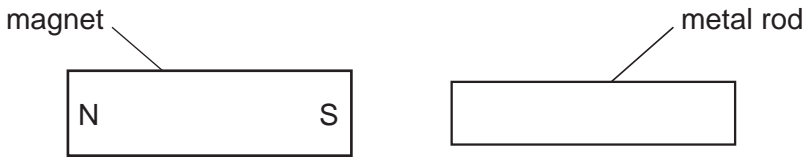

A bar magnet is brought near to a metal rod.

The magnet is now turned around so that the N-pole is on the right. The magnet is again brought near to the metal rod.

In both cases the metal rod is attracted to the magnet.

What could the metal rod be?

A another bar magnet

B a piece of aluminium

C a piece of copper

D a piece of iron

38 Which row correctly states whether the unit for electromotive force (e.m.f.), mass and weight is the newton?

	electromotive force (e.m.f.)	mass	weight
A	no	no	yes
B	no	yes	yes
C	yes	no	no
D	yes	yes	no

39

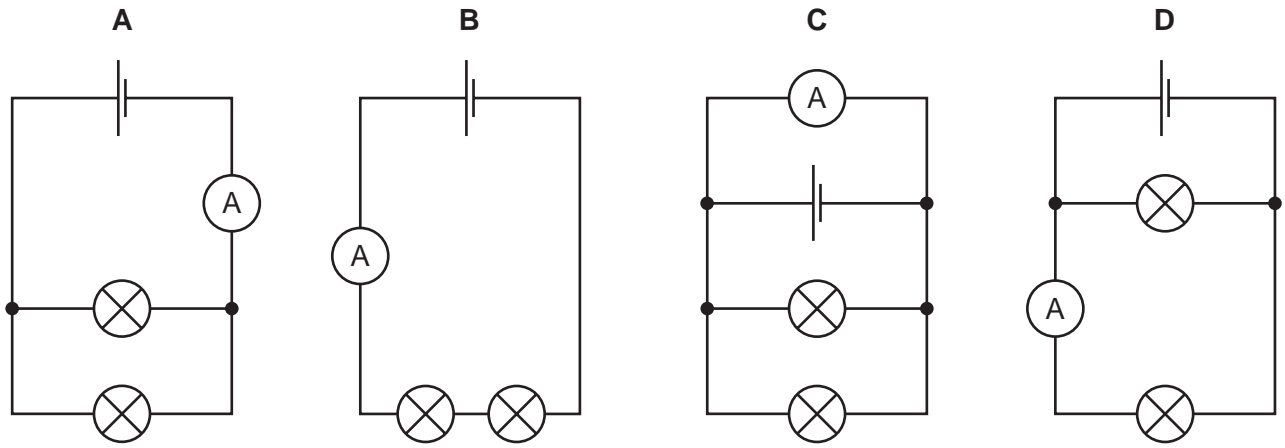

The diagrams show four circuits.

Which circuit contains two lamps connected in parallel with each other, and contains an ammeter that measures the total current in the two lamps?

40 Which statement about radioactive emissions is correct?

A α-particles are the least penetrating and are positively charged.

B β-particles are the least penetrating and are negatively charged.

C β-particles are the most penetrating and are positively charged.

D γ-rays are the most penetrating and are negatively charged.

Permission to reproduce items where third-party owned material protected by copyright is included has been sought and cleared where possible. Every reasonable effort has been made by the publisher (UCLES) to trace copyright holders, but if any items requiring clearance have unwittingly been included, the publisher will be pleased to make amends at the earliest possible opportunity.

To avoid the issue of disclosure of answer-related information to candidates, all copyright acknowledgements are reproduced online in the Cambridge International Examinations Copyright Acknowledgements Booklet. This is produced for each series of examinations and is freely available to download at www.cie.org.uk after the live examination series.

Cambridge International Examinations is part of the Cambridge Assessment Group. Cambridge Assessment is the brand name of University of Cambridge Local Examinations Syndicate (UCLES), which is itself a department of the University of Cambridge.

© UCLES 2018

The Periodic Table of Elements

Key

atomic number
atomic symbol
name
relative atomic mass

Group I	Group II											Group III	Group IV	Group V	Group VI	Group VII	Group VIII
							1 H hydrogen 1										2 He helium 4
3 Li lithium 7	4 Be beryllium 9											5 B boron 11	6 C carbon 12	7 N nitrogen 14	8 O oxygen 16	9 F fluorine 19	10 Ne neon 20
11 Na sodium 23	12 Mg magnesium 24											13 Al aluminium 27	14 Si silicon 28	15 P phosphorus 31	16 S sulfur 32	17 Cl chlorine 35.5	18 Ar argon 40
19 K potassium 39	20 Ca calcium 40	21 Sc scandium 45	22 Ti titanium 48	23 V vanadium 51	24 Cr chromium 52	25 Mn manganese 55	26 Fe iron 56	27 Co cobalt 59	28 Ni nickel 59	29 Cu copper 64	30 Zn zinc 65	31 Ga gallium 70	32 Ge germanium 73	33 As arsenic 75	34 Se selenium 79	35 Br bromine 80	36 Kr krypton 84
37 Rb rubidium 85	38 Sr strontium 88	39 Y yttrium 89	40 Zr zirconium 91	41 Nb niobium 93	42 Mo molybdenum 96	43 Tc technetium –	44 Ru ruthenium 101	45 Rh rhodium 103	46 Pd palladium 106	47 Ag silver 108	48 Cd cadmium 112	49 In indium 115	50 Sn tin 119	51 Sb antimony 122	52 Te tellurium 128	53 I iodine 127	54 Xe xenon 131
55 Cs caesium 133	56 Ba barium 137	57–71 lanthanoids	72 Hf hafnium 178	73 Ta tantalum 181	74 W tungsten 184	75 Re rhenium 186	76 Os osmium 190	77 Ir iridium 192	78 Pt platinum 195	79 Au gold 197	80 Hg mercury 201	81 Tl thallium 204	82 Pb lead 207	83 Bi bismuth 209	84 Po polonium –	85 At astatine –	86 Rn radon –
87 Fr francium –	88 Ra radium –	89–103 actinoids	104 Rf rutherfordium –	105 Db dubnium –	106 Sg seaborgium –	107 Bh bohrium –	108 Hs hassium –	109 Mt meitnerium –	110 Ds darmstadtium –	111 Rg roentgenium –	112 Cn copernicium –		114 Fl flerovium –		116 Lv livermorium –		

lanthanoids	57 La lanthanum 139	58 Ce cerium 140	59 Pr praseodymium 141	60 Nd neodymium 144	61 Pm promethium –	62 Sm samarium 150	63 Eu europium 152	64 Gd gadolinium 157	65 Tb terbium 159	66 Dy dysprosium 163	67 Ho holmium 165	68 Er erbium 167	69 Tm thulium 169	70 Yb ytterbium 173	71 Lu lutetium 175
actinoids	89 Ac actinium –	90 Th thorium 232	91 Pa protactinium 231	92 U uranium 238	93 Np neptunium –	94 Pu plutonium –	95 Am americium –	96 Cm curium –	97 Bk berkelium –	98 Cf californium –	99 Es einsteinium –	100 Fm fermium –	101 Md mendelevium –	102 No nobelium –	103 Lr lawrencium –

The volume of one mole of any gas is 24 dm^3 at room temperature and pressure (r.t.p.).

© UCLES 2018

PMT